Draw coins or notes into the purses to show the correct amount.

c 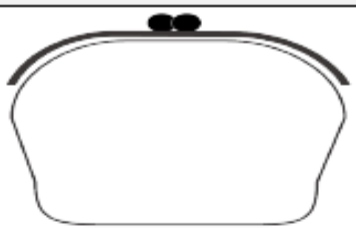	d 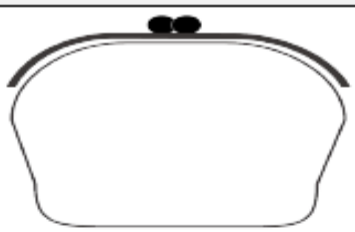
79p	93p
e 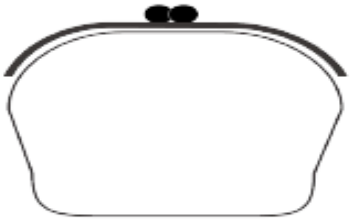	f 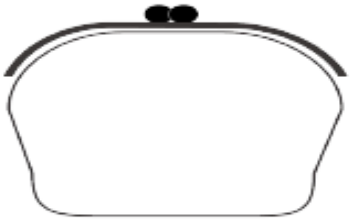
£3 and 20p	£5 and 70p
g 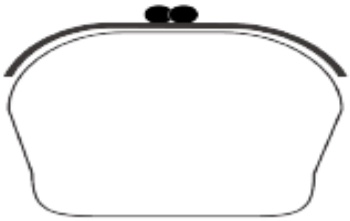	h 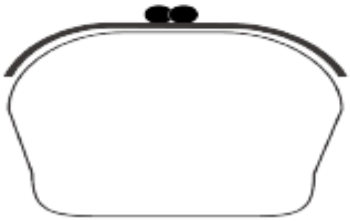
£6 and 42p	£10 and 90p

Circle the coins that you could use to make the amounts.

a 23p 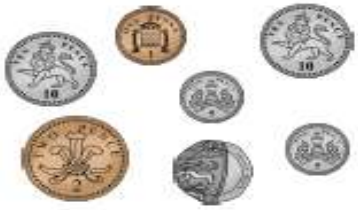	b 28p 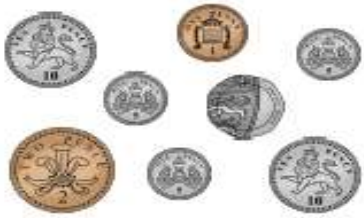	c 32p 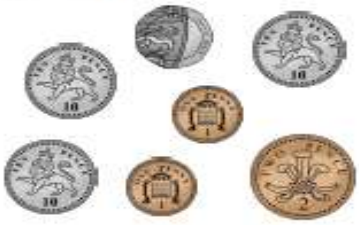
d 37p 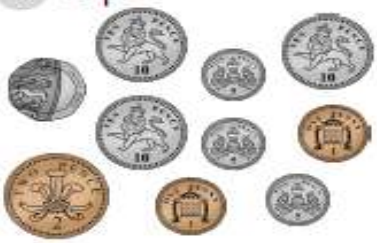	e 46p 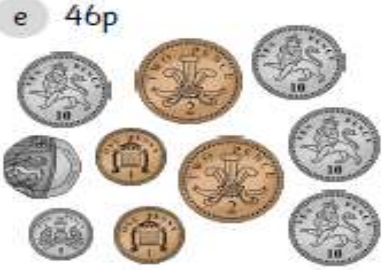	f 49p 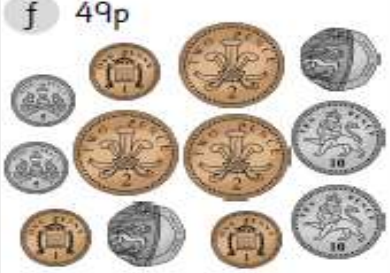
g 51p 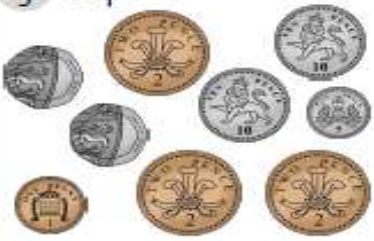	h 54p 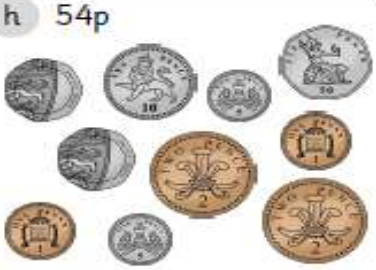	i 56p 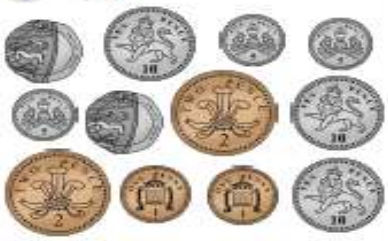