Draw coins or notes in the purses to show the correct amount.

a 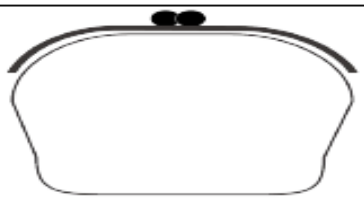	b 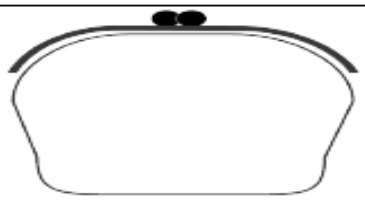
22p	36p
c 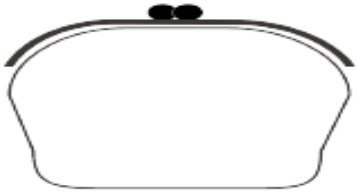	d 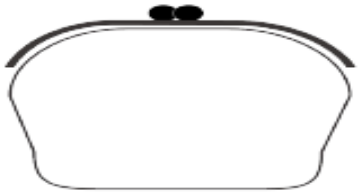
79p	93p
e 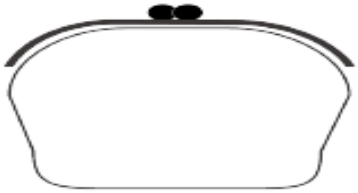	f 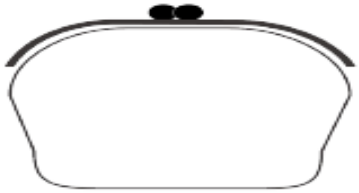
£3 and 20p	£5 and 70p

Circle the coins that you could use to make the amounts.

a 15p 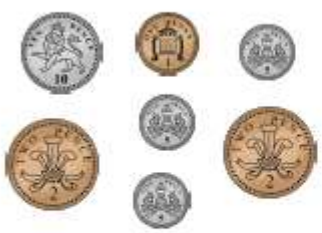	b 20p 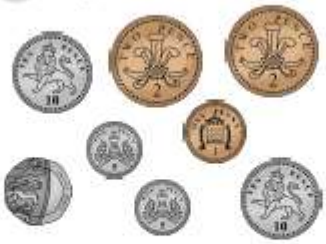	c 23p 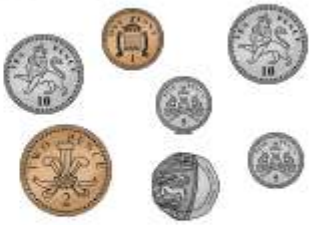
d 28p 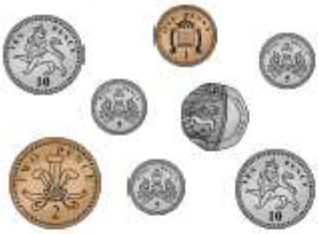	e 30p 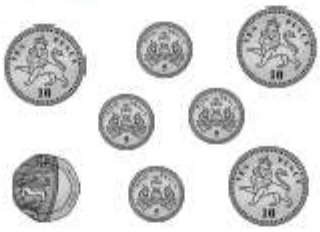	f 32p 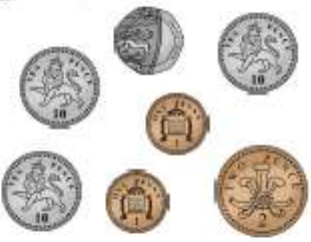
g 37p 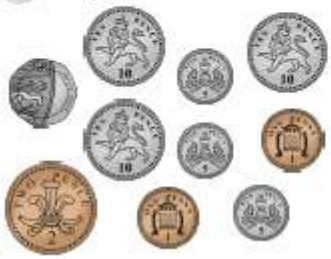	h 46p 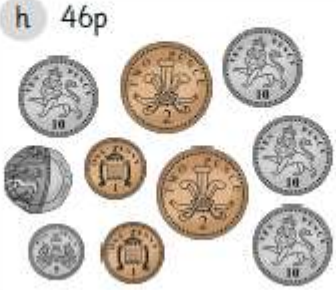	i 54p 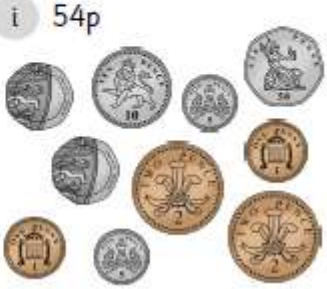