Draw money into the boxes.

a 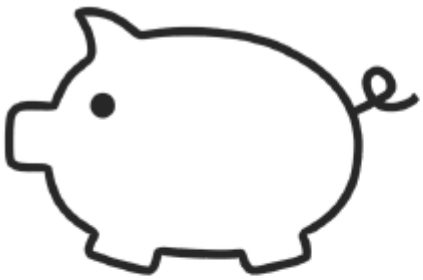	b 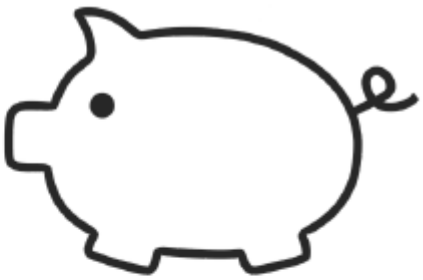
7p	12p
c 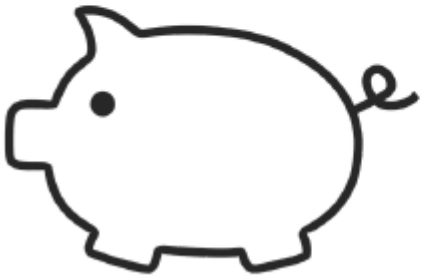	d 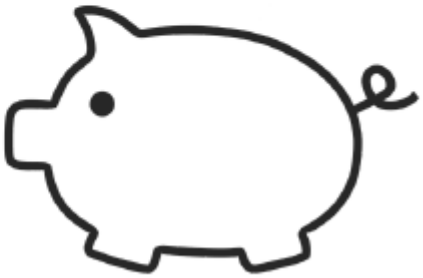
22p	36p

Circle the coins that you could use to make the amounts.

a 11p 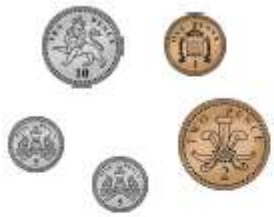	b 15p 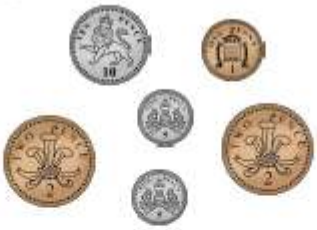	c 20p 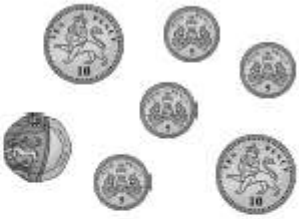
d 23p 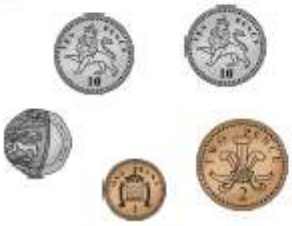	e 28p 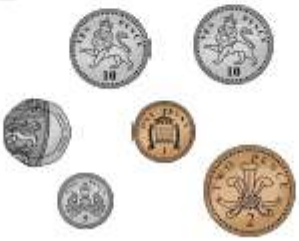	f 30p 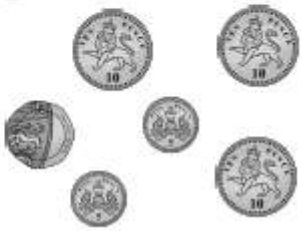